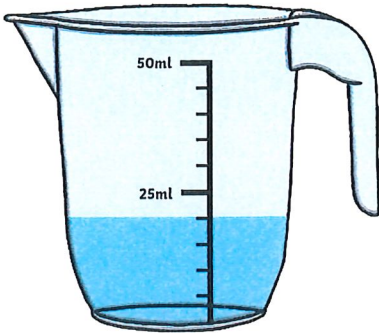


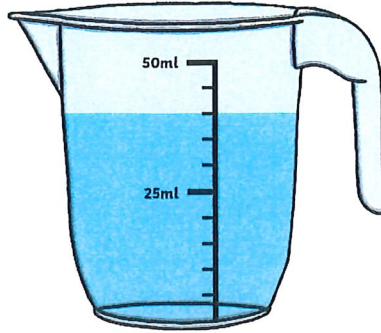
Measuring Volume

Aim: I can measure volume of liquid in millilitres.


Approximately how much water is in each jug?




1. _____ ml



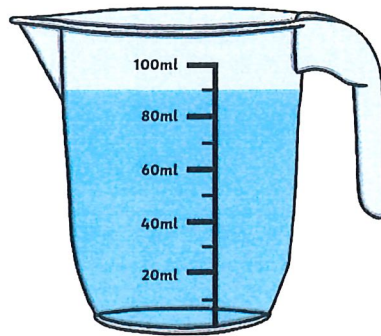
2. _____ ml



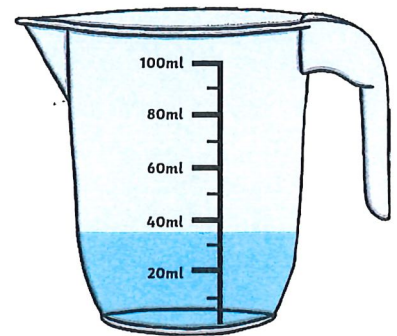
3. _____ ml



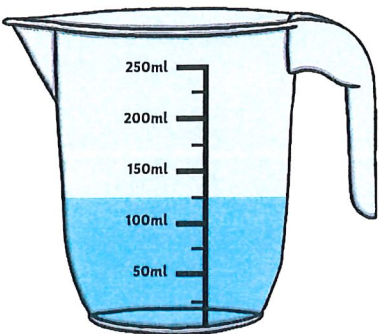
4. _____ ml



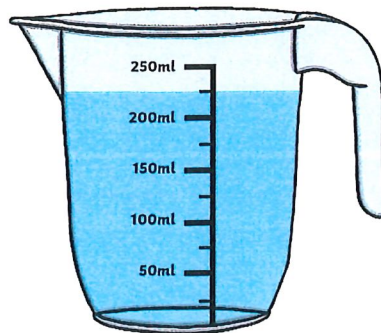
5. _____ ml



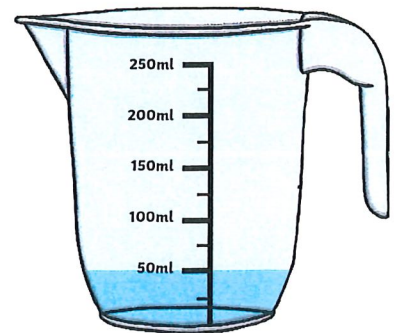
6. _____ ml



7. _____ ml



8. _____ ml



9. _____ ml

15ml

50ml

60ml

90ml

225ml

40ml

125ml

20ml

35ml